AST251 Project 3 – Evaluating Claims of Extraterrestrial Messaging
smithai3
Planet 2

Wednesday 6th July, 2078

We have identified what may be an indication of extraterrestrial intelligence, as well as the planet where it may have originated. This document summarizes the information gathered so far about the candidate message and its candidate planet of origin.

Potential evidence for extraterrestrial intelligence

Astronomers have detected a narrowband microwave transmission that appears to have originated from this planet's solar system. The transmission is believed to contain an image and is displayed below with the most likely aspect ratio. The transmission has been observed to repeat itself regularly. The transmission is shown below:

```
1110000000000000000000000000000000000000000000000000000000111
1110111111111110000001000000101111101111100100000010111110111
1110111111111110000011100000110111101111100110000011011110111
1110111111111110000111110000111011101111100111000011101110111
1110111111111110001111111000111101101111100111100011110110111
1110111111111110011111111100111110101111100111110011111010111
1110000000000000000000000000000000000000000000000000000000111
```

This signal was first noticed at UTC 2078-01-15/16:16.

Parameters of the candidate planet of origin and its host star

Spectral Type	M
Stellar Luminosity (Solar Units)	0.00591
Stellar Mass (Solar Masses)	0.249
Distance to Star (lightyears)	227.1
Planet Mass (Earth masses)	0.7
Atmospheric Pressure (atm)	17.1

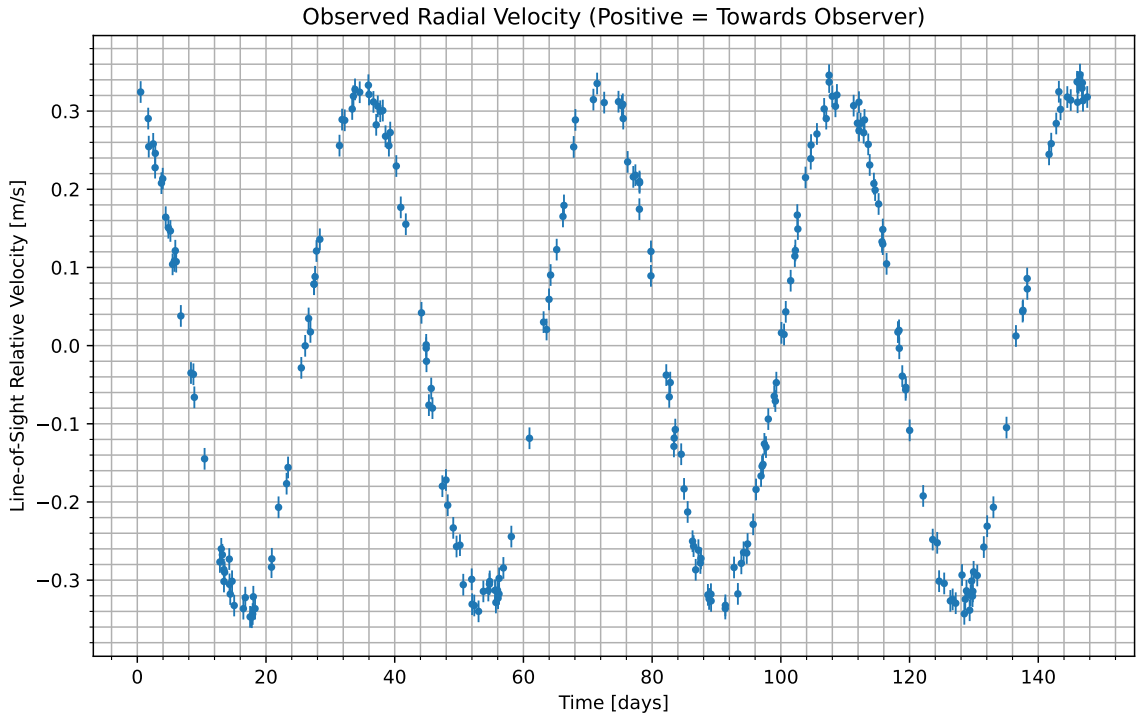

Figure 1: We have isolated the radial velocity of the host star due to the candidate planet. Data begins at UTC 2078-01-18/11:16. Positive values indicate the velocity at which the star is moving towards us; negative indicate the velocity at which it is moving away.

Atmospheric composition of the candidate planet (percent by volume)

Molecule	Concentration
N_2	26.6
CO_2	28
H_2	7.04
O_2	15.6
H_2O	22.7

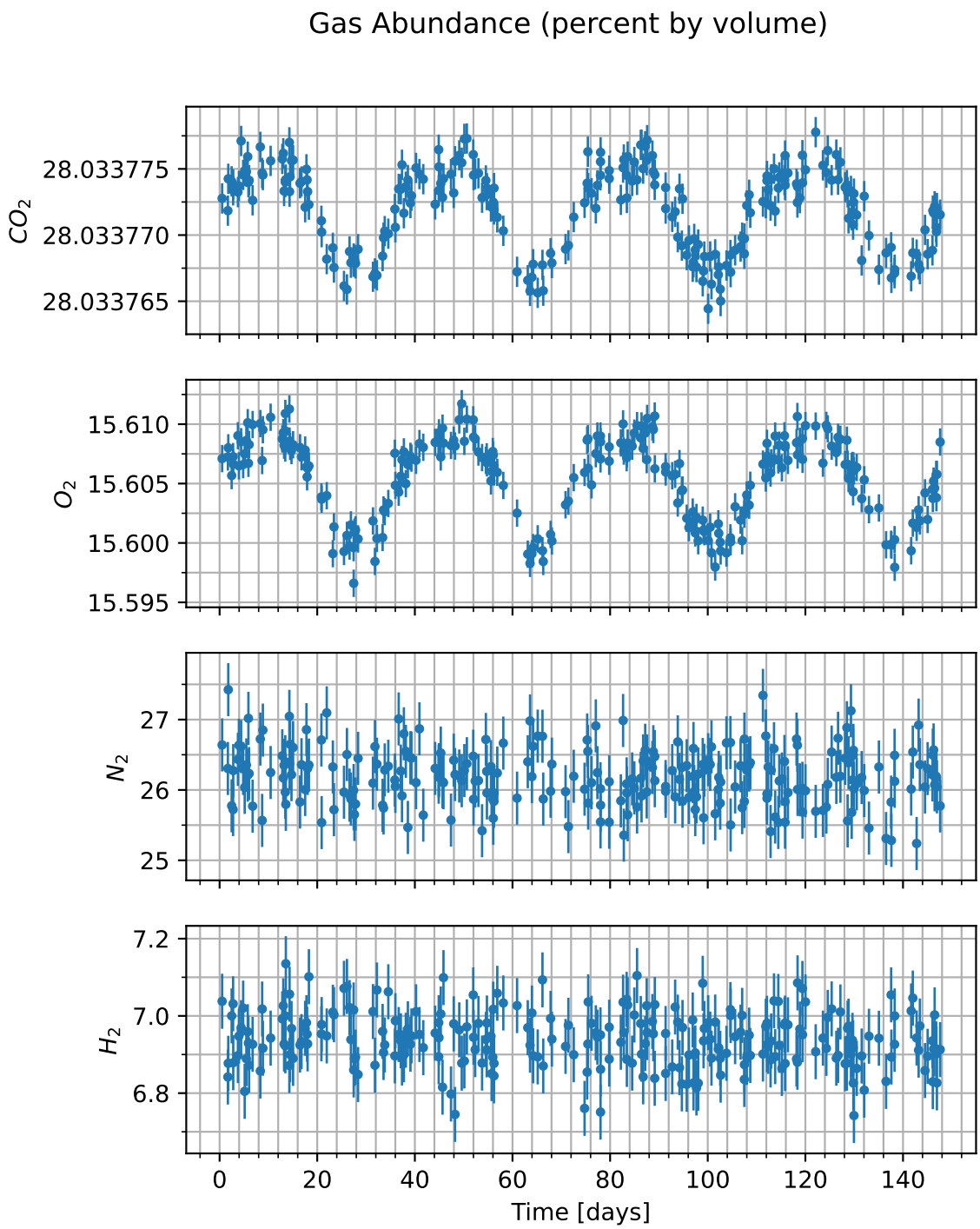

Figure 2: Concentration of various gases in the atmosphere of the candidate planet versus time. Note that the y-axis will usually only show the variation multiplied by some factor, shown in the upper left, and then added to some normal amount, also in the upper-left.

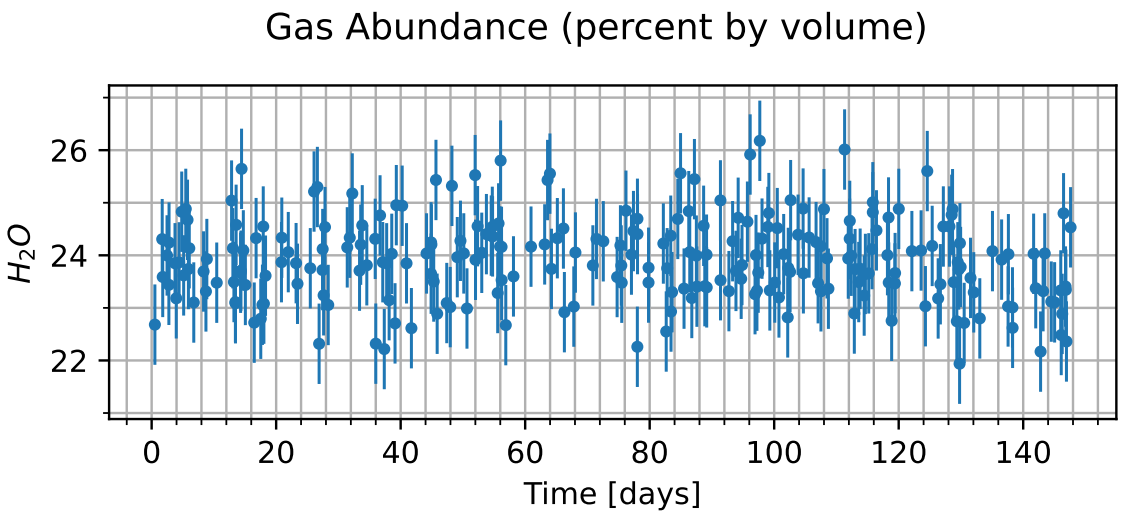

Figure 3: Concentration of various additional gases in the atmosphere of the candidate planet versus time. Note that the y-axis will usually only show the variation multiplied by some factor, shown in the upper left, and then added to some normal amount, also in the upper-left.

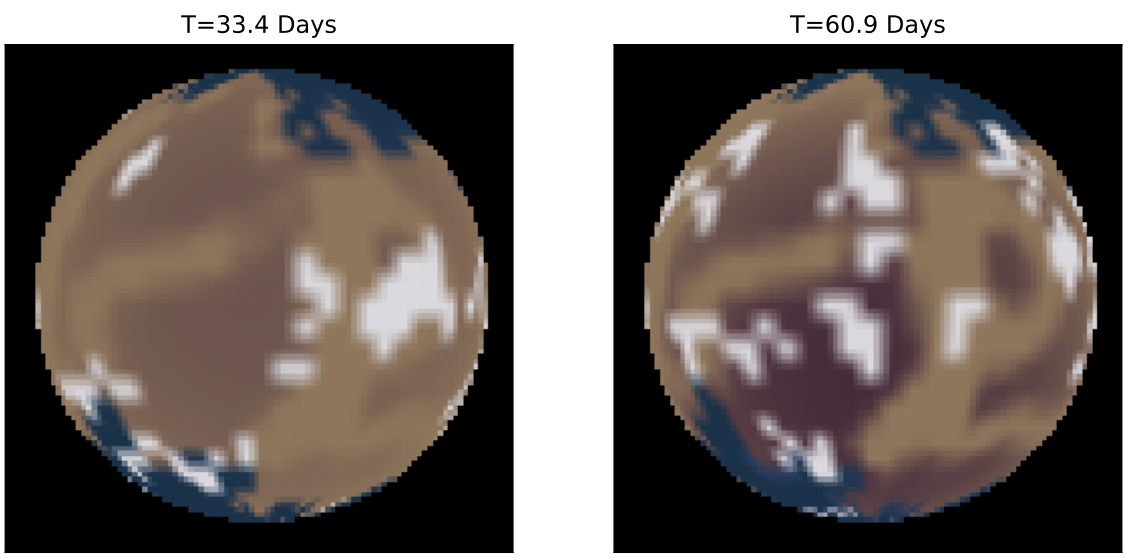

Figure 4: Maps of the surface of the candidate planet taken at two different times. Times are indicated above each image relative to the times shown in the radial velocity curve. Those maps are shown here. Tan areas indicate what we believe to be land, while blue-ish areas indicate what we believe to be liquid regions of some kind. Other colors present reflect the visible color as best as we are able to measure.