AST251 Project 3 – Evaluating Claims of Extraterrestrial Messaging
luashle1
Planet 3

Monday 20th December, 2083

We have identified what may be an indication of extraterrestrial intelligence, as well as the planet where it may have originated. This document summarizes the information gathered so far about the candidate message and its candidate planet of origin.

Potential evidence for extraterrestrial intelligence

Astronomers have detected a narrowband radio transmission that appears to have originated from this planet's solar system. The transmission is believed to contain an image and is displayed below with the most likely aspect ratio. The transmission has been observed to repeat itself regularly. The transmission is shown below:

```
1101100000110000000000000000000000000000000100000000000011011
1101100011111100000000000000000000000000010000000000000011011
1101100011111100000000001010100001000000001000001000000011011
1101100111111100010010010101000010100000100000010000011011
1101100111111100000000010101000000000000100000100000011011
1101100011111101000000000000000000000000100000000000011011
1101100011111100000000000000000000000000100000000000011011
```

This signal was first noticed at UTC 2083-10-23/12:07.

Parameters of the candidate planet of origin and its host star

Spectral Type	M
Stellar Luminosity (Solar Units)	0.000251
Stellar Mass (Solar Masses)	0.0931
Distance to Star (lightyears)	51.2
Planet Mass (Earth masses)	1.2
Atmospheric Pressure (atm)	3.2

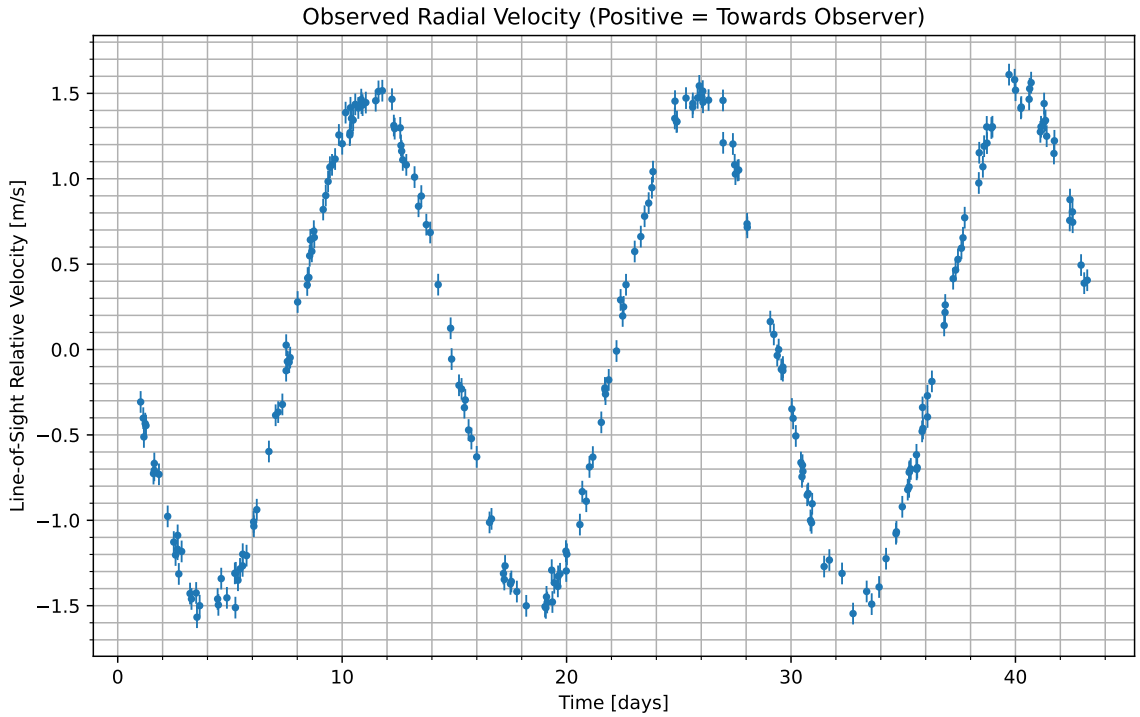

Figure 1: We have isolated the radial velocity of the host star due to the candidate planet. Data begins at UTC 2083-10-26/09:18. Positive values indicate the velocity at which the star is moving towards us; negative indicate the velocity at which it is moving away.

Atmospheric composition of the candidate planet (percent by volume)

Molecule	Concentration
H_2S	24.5
N_2	14.5
CO_2	3.52
SO	22.6
SO_2	23.1
HF	0.349
CO	5.22
S_2O	0.000418
S_2O_2	1.04E-05

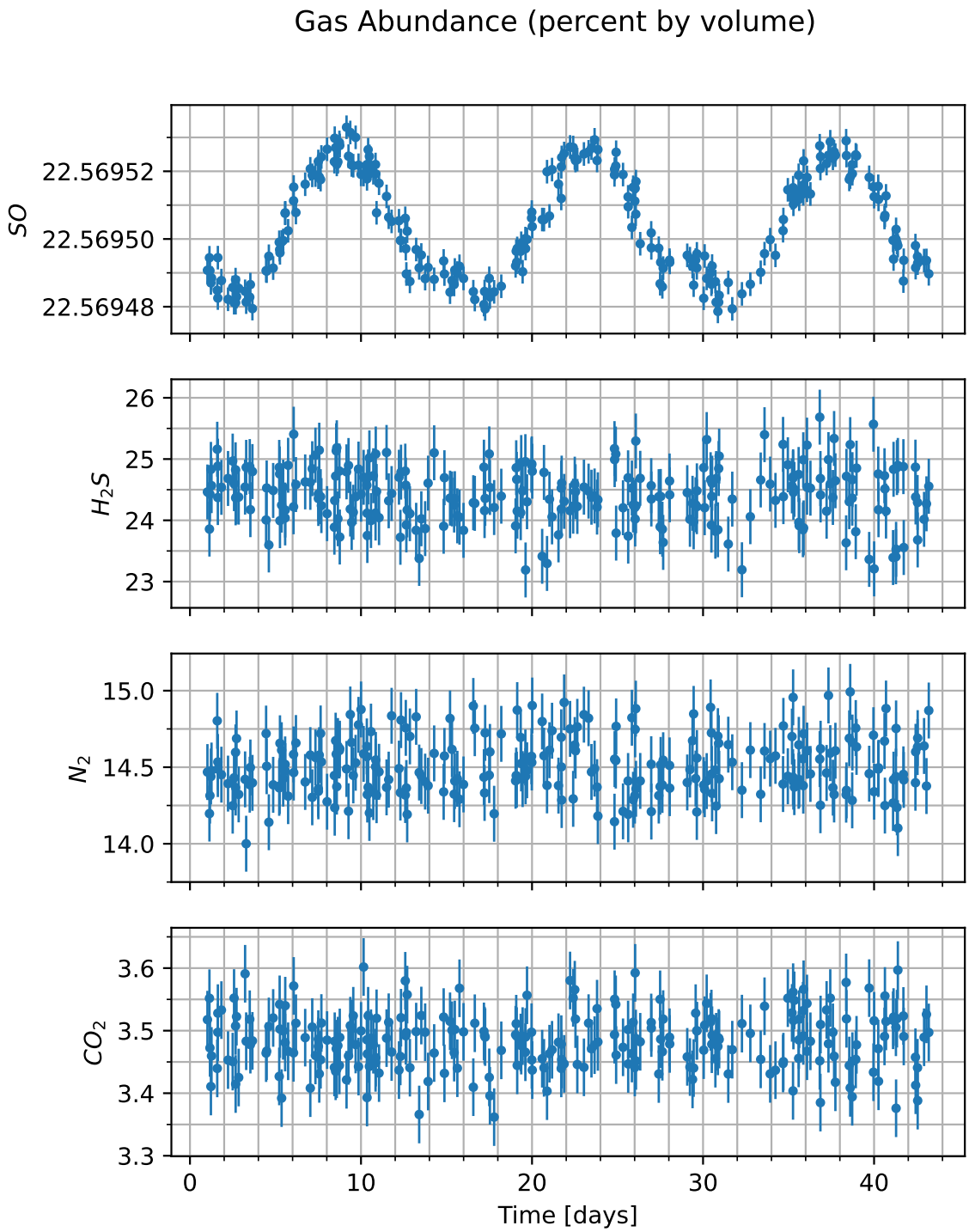

Figure 2: Concentration of various gases in the atmosphere of the candidate planet versus time. Note that the y-axis will usually only show the variation multiplied by some factor, shown in the upper left, and then added to some normal amount, also in the upper-left.

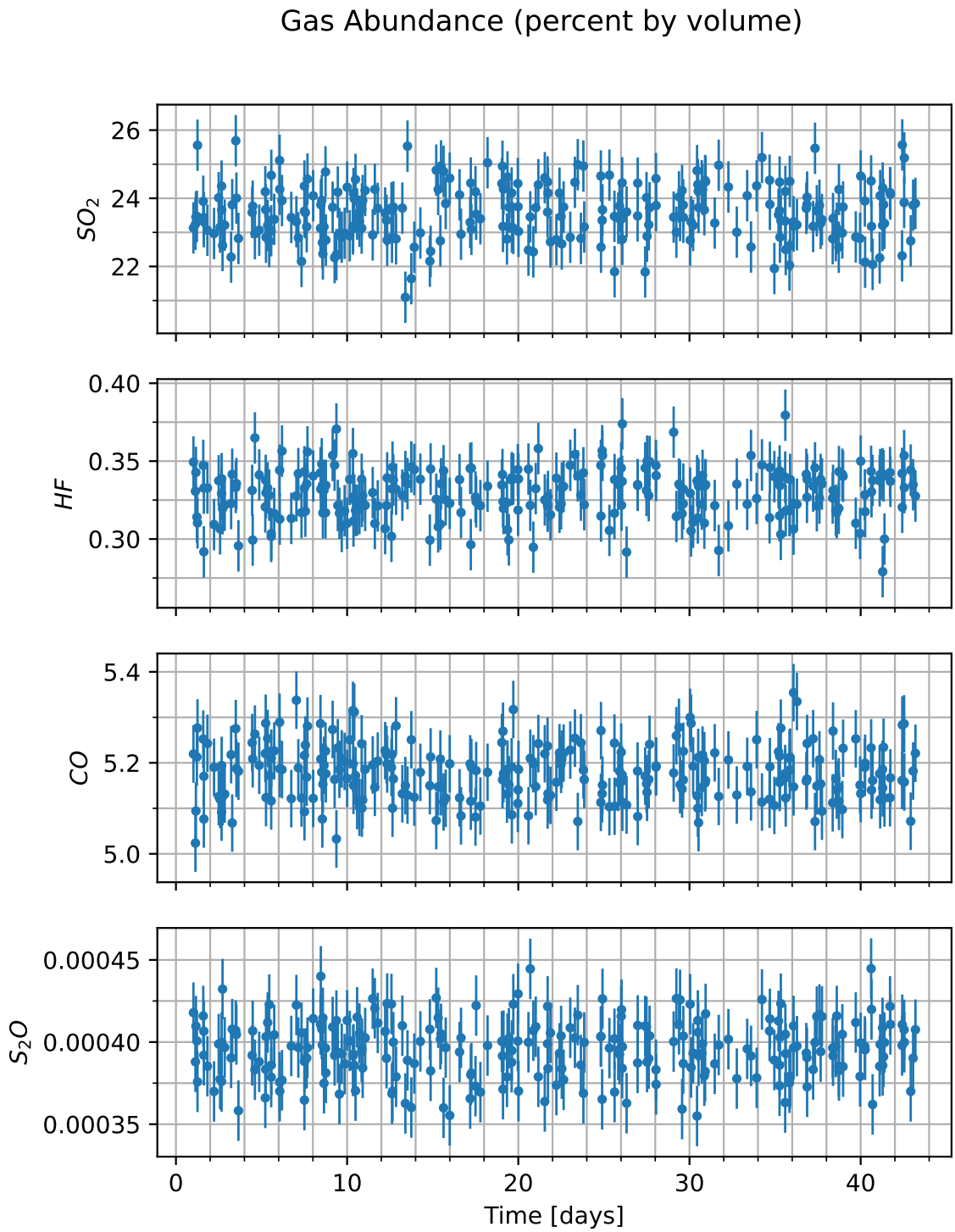

Figure 3: Concentration of various additional gases in the atmosphere of the candidate planet versus time. Note that the y-axis will usually only show the variation multiplied by some factor, shown in the upper left, and then added to some normal amount, also in the upper-left.

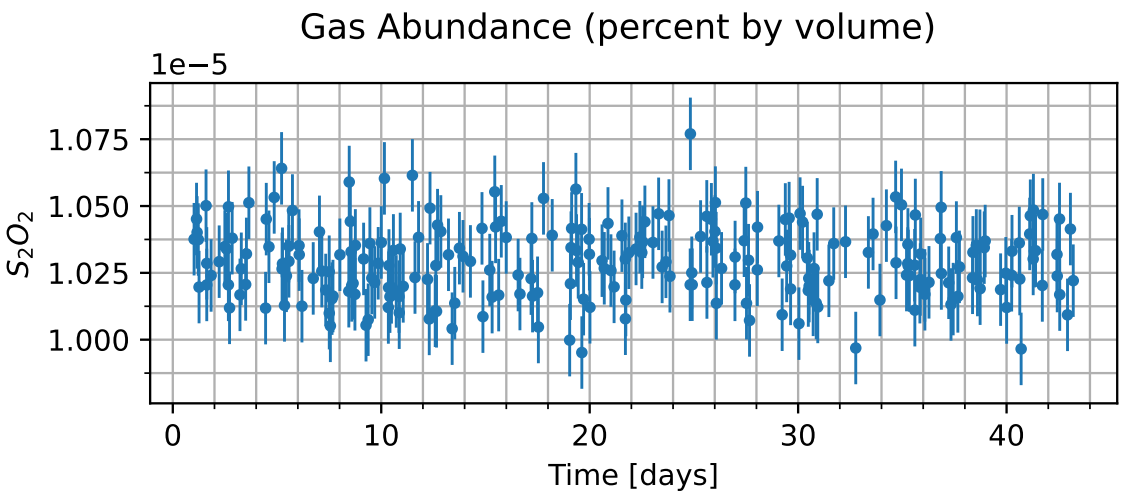

Figure 4: Concentration of various additional gases in the atmosphere of the candidate planet versus time. Note that the y-axis will usually only show the variation multiplied by some factor, shown in the upper left, and then added to some normal amount, also in the upper-left.

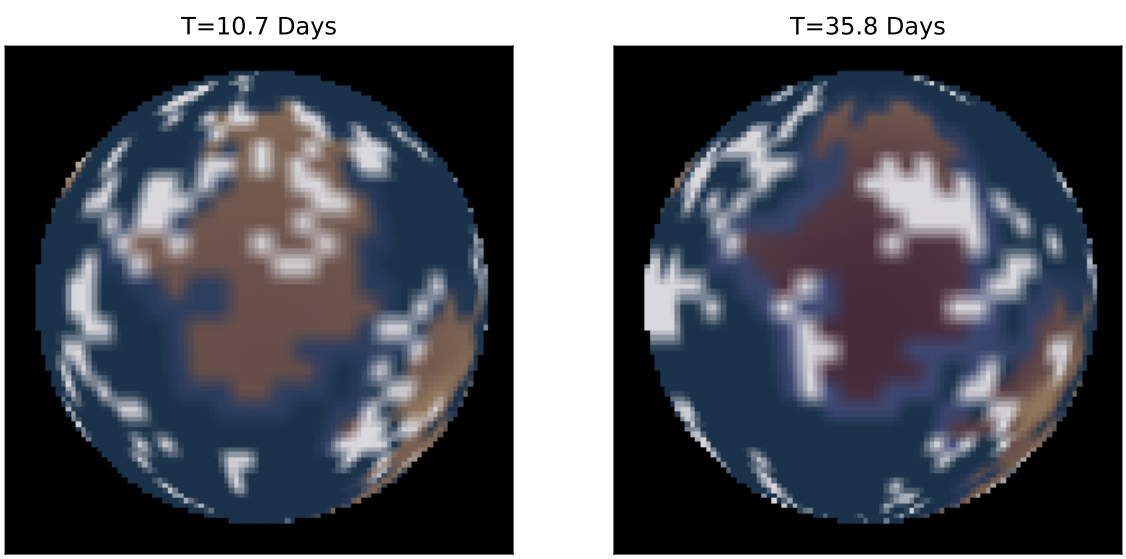

Figure 5: Maps of the surface of the candidate planet taken at two different times. Times are indicated above each image relative to the times shown in the radial velocity curve. Those maps are shown here. Tan areas indicate what we believe to be land, while blue-ish areas indicate what we believe to be liquid regions of some kind. Other colors present reflect the visible color as best as we are able to measure.