AST251 Project 3 – Evaluating Claims of Extraterrestrial Messaging
leesowo2
Planet 1

Tuesday 26th April, 2089

We have identified what may be an indication of extraterrestrial intelligence, as well as the planet where it may have originated. This document summarizes the information gathered so far about the candidate message and its candidate planet of origin.

Potential evidence for extraterrestrial intelligence

Astronomers have detected a narrowband microwave transmission that appears to have originated from this planet's solar system. The transmission is believed to contain an image and is displayed below with the most likely aspect ratio. The transmission has been observed to repeat itself regularly. The transmission is shown below:

```
0101111111111111111111111111111111111111111111111111111111111010
0101100000011010000001111000111100000011010000001111000111010
0101110000011001000001110111011110000011001000001110000011010
0101111000011000100001101111101111000011000100001100000001010
0101111100011000010001101111101111100011000010001100000001010
0101111110011000001001101111101111110011000001001100000001010
0101111111011000000101110111011111111011000000101110000011010
0101111111111111111111111000111111111111111111111111000111010
```

This signal was first noticed at UTC 2086-01-02/04:13.

Parameters of the candidate planet of origin and its host star

Spectral Type	K
Stellar Luminosity (Solar Units)	0.0681
Stellar Mass (Solar Masses)	0.511
Distance to Star (lightyears)	891.4
Planet Mass (Earth masses)	1.7
Atmospheric Pressure (atm)	4.2

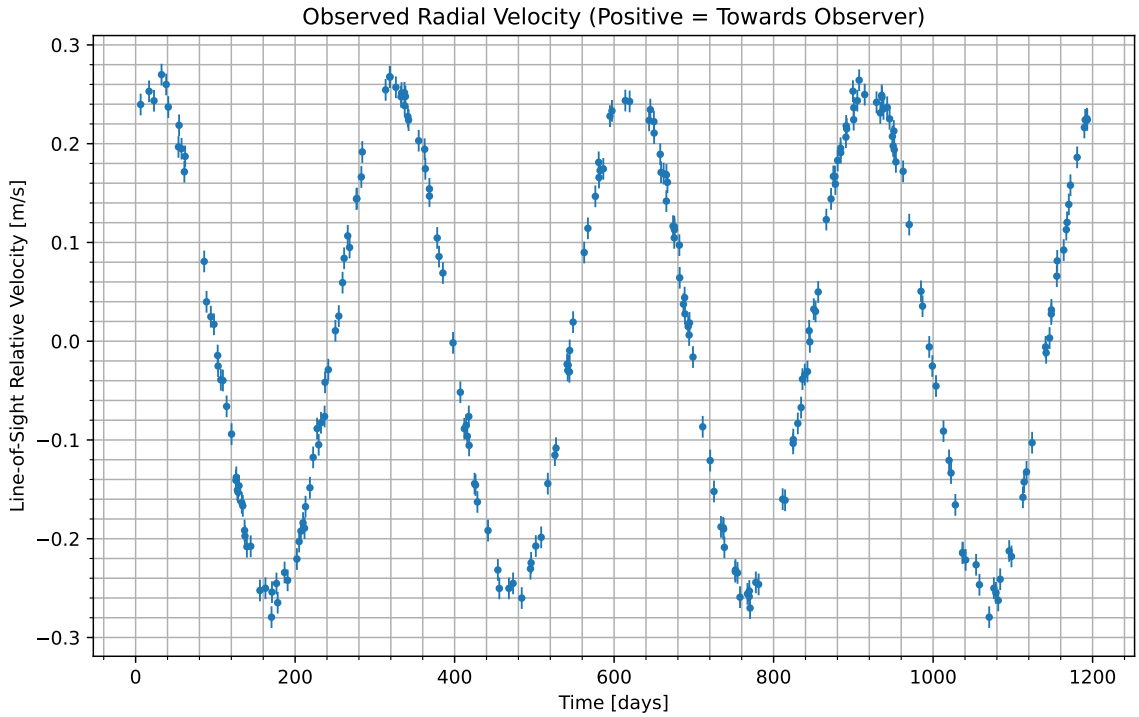

Figure 1: We have isolated the radial velocity of the host star due to the candidate planet. Data begins at UTC 2086-01-03/10:51. Positive values indicate the velocity at which the star is moving towards us; negative indicate the velocity at which it is moving away.

Atmospheric composition of the candidate planet (percent by volume)

Molecule	Concentration
CO_2	39
N_2	6.33
CO	29.6
CH_4	19.7
NH_3	0.635
HCN	4.73

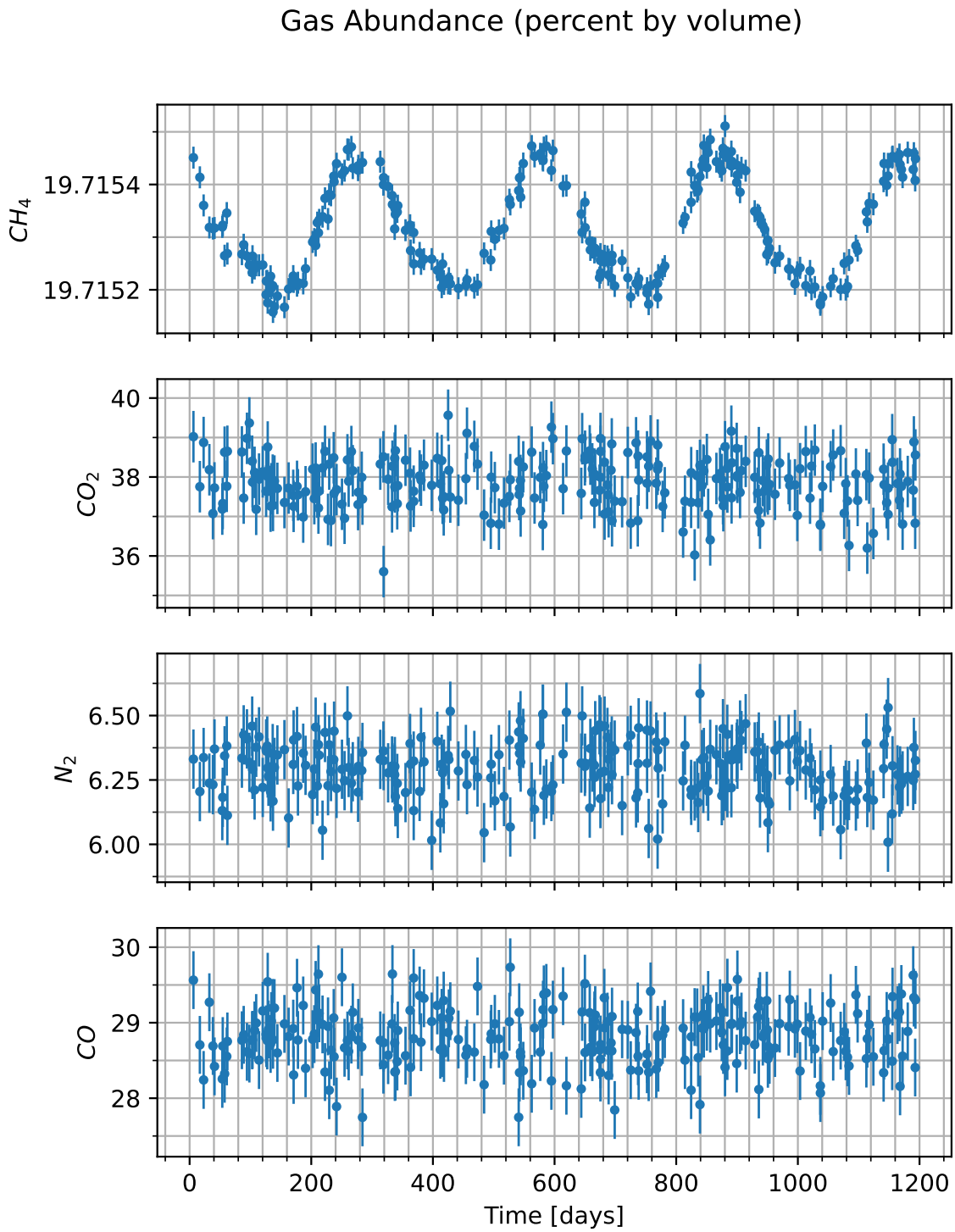

Figure 2: Concentration of various gases in the atmosphere of the candidate planet versus time. Note that the y-axis will usually only show the variation multiplied by some factor, shown in the upper left, and then added to some normal amount, also in the upper-left.

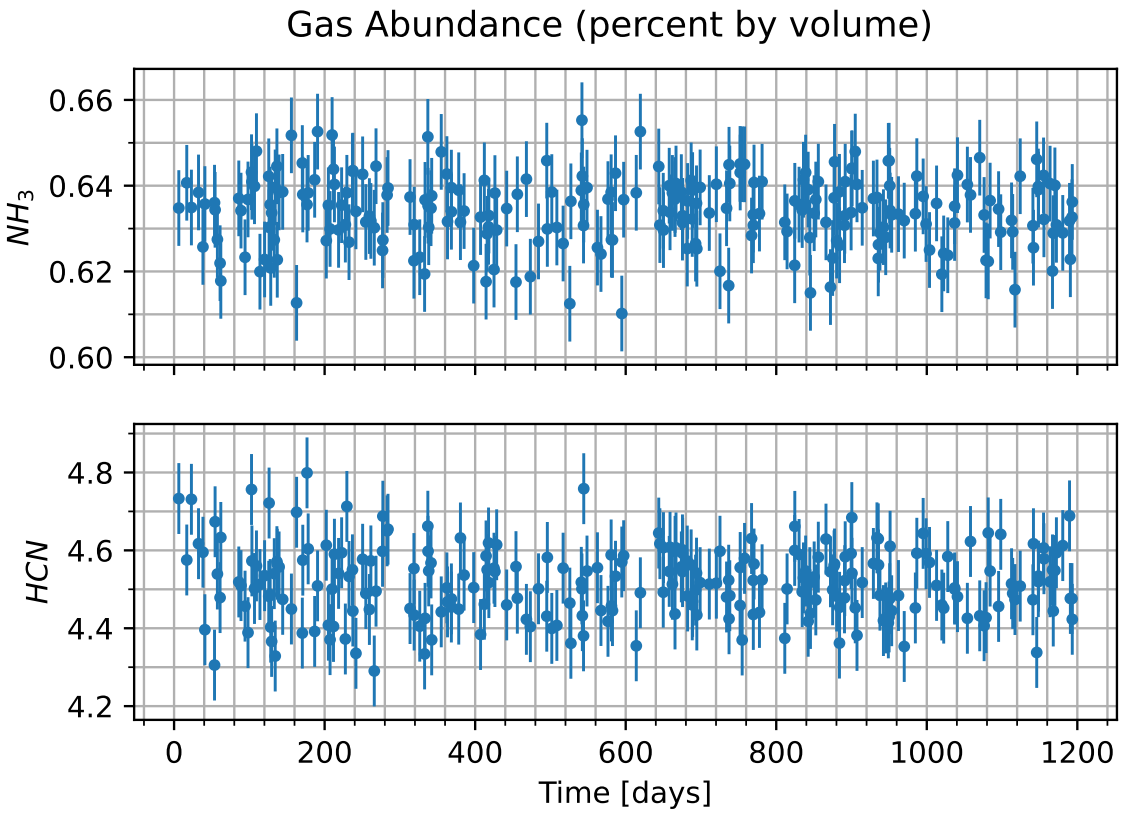

Figure 3: Concentration of various additional gases in the atmosphere of the candidate planet versus time. Note that the y-axis will usually only show the variation multiplied by some factor, shown in the upper left, and then added to some normal amount, also in the upper-left.

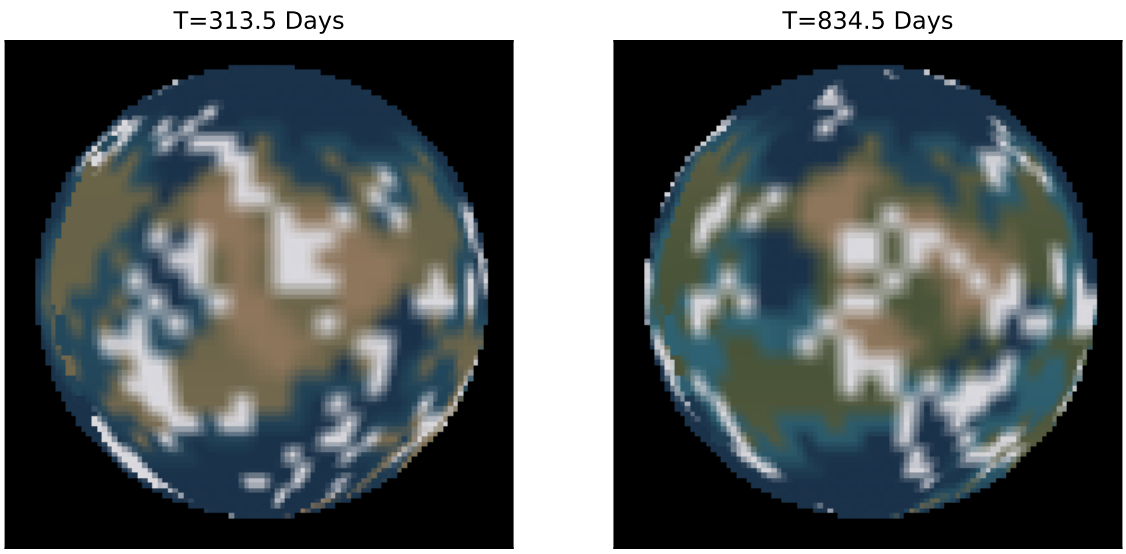

Figure 4: Maps of the surface of the candidate planet taken at two different times. Times are indicated above each image relative to the times shown in the radial velocity curve. Those maps are shown here. Tan areas indicate what we believe to be land, while blue-ish areas indicate what we believe to be liquid regions of some kind. Other colors present reflect the visible color as best as we are able to measure.