AST251 Project 3 – Evaluating Claims of Extraterrestrial Messaging
houjiny1
Planet 3

Friday 4th July, 2081

We have identified what may be an indication of extraterrestrial intelligence, as well as the planet where it may have originated. This document summarizes the information gathered so far about the candidate message and its candidate planet of origin.

Potential evidence for extraterrestrial intelligence

Astronomers have detected a narrowband microwave transmission that appears to have originated from this planet's solar system. The transmission is believed to contain an image and is displayed below with the most likely aspect ratio. The transmission lasted a short duration and then stopped. The transmission is shown below:

```
001111111111111111111111111111111111111111111111111111111111111111100
001101111111110000001100000000000000110000000111100000011000000000100
001100111111110000000010000000000000011100000011100111100100000000100
001100011111110000000010000000000000001111000001110111111010000000100
001100001111110000000010000000000000011111000011101111110100000000100
001100000111110000000010000000000000011111100011101111110100000000100
001100000011110000000010000000000000011111110011101111110100000000100
001100000001110000000010000000000000011111111011100111100100000000100
001111111111111000001111111111111111111111111111100000011111111111100
```

This signal was first noticed at UTC 2056-04-07/22:52.

Parameters of the candidate planet of origin and its host star

Spectral Type	F
Stellar Luminosity (Solar Units)	1.77
Stellar Mass (Solar Masses)	1.15
Distance to Star (lightyears)	149.4
Planet Mass (Earth masses)	0.5
Atmospheric Pressure (atm)	9.6

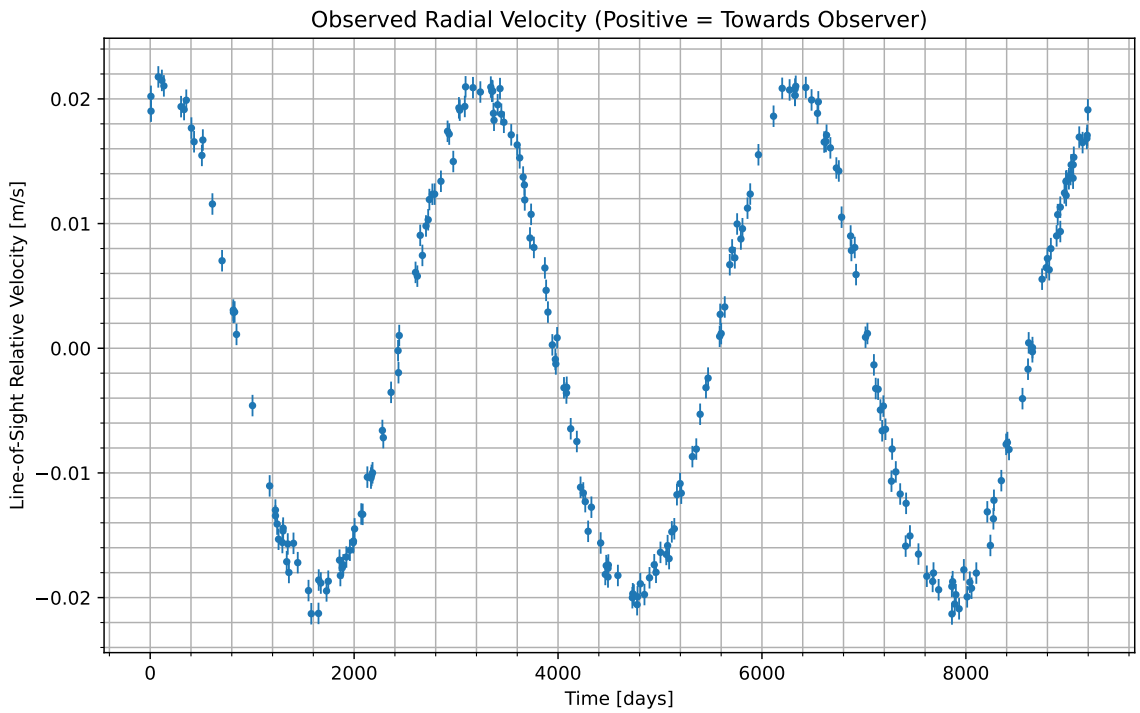

Figure 1: We have isolated the radial velocity of the host star due to the candidate planet. Data begins at UTC 2056-04-08/10:30. Positive values indicate the velocity at which the star is moving towards us; negative indicate the velocity at which it is moving away.

Atmospheric composition of the candidate planet (percent by volume)

Molecule	Concentration
N_2	48.3
CO_2	9.81
H_2	9.05
O_2	21.7
H_2O	11.1

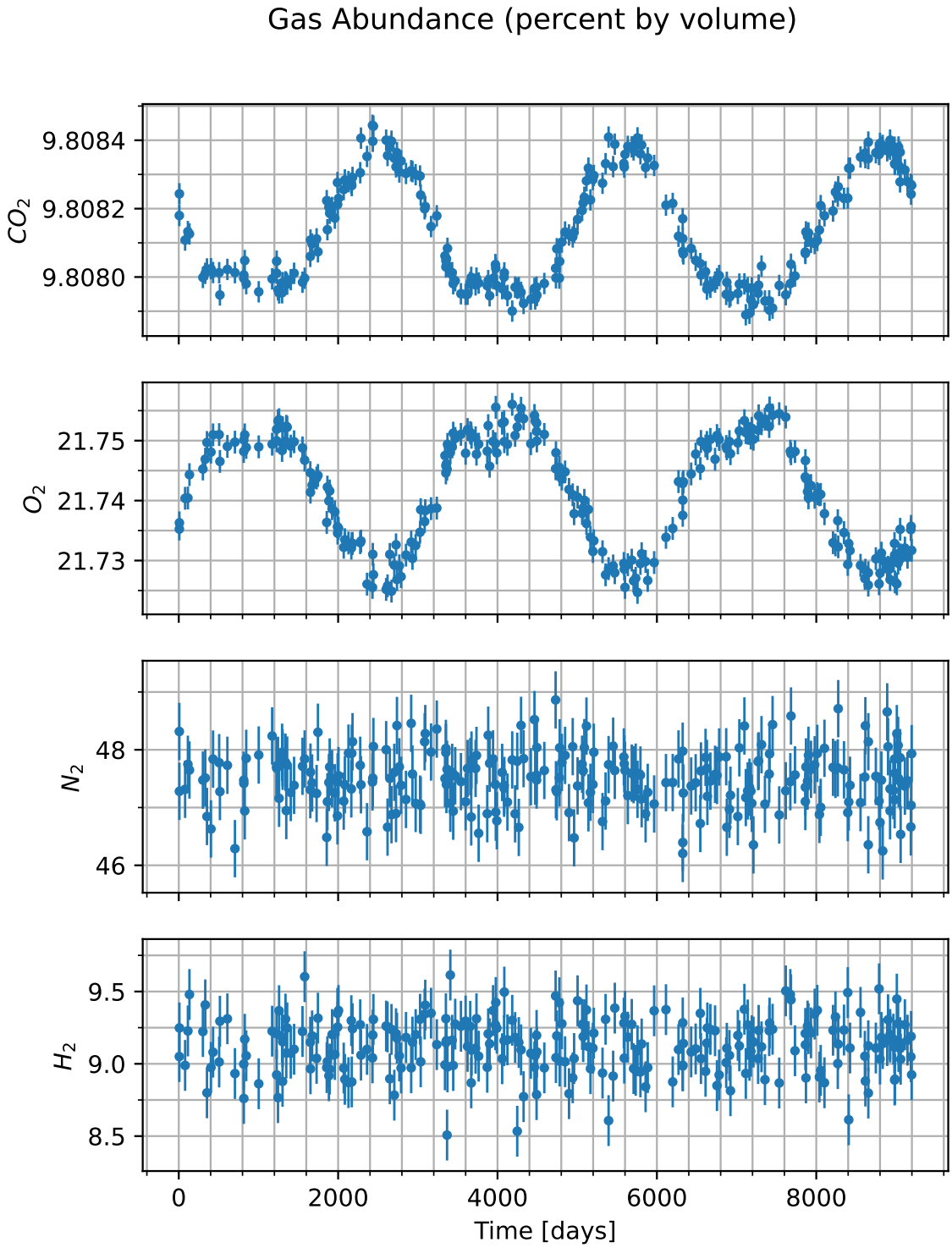

Figure 2: Concentration of various gases in the atmosphere of the candidate planet versus time. Note that the y-axis will usually only show the variation multiplied by some factor, shown in the upper left, and then added to some normal amount, also in the upper-left.

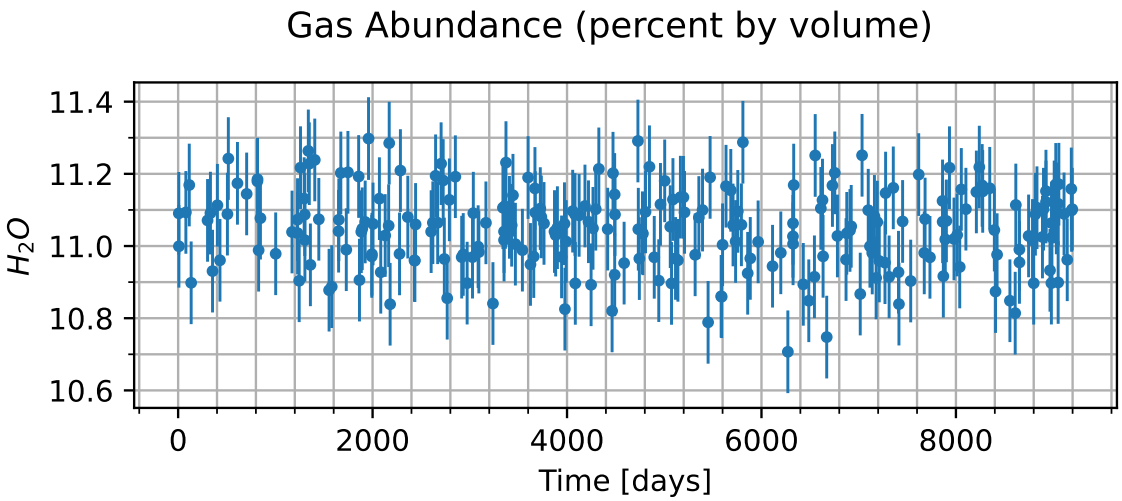

Figure 3: Concentration of various additional gases in the atmosphere of the candidate planet versus time. Note that the y-axis will usually only show the variation multiplied by some factor, shown in the upper left, and then added to some normal amount, also in the upper-left.

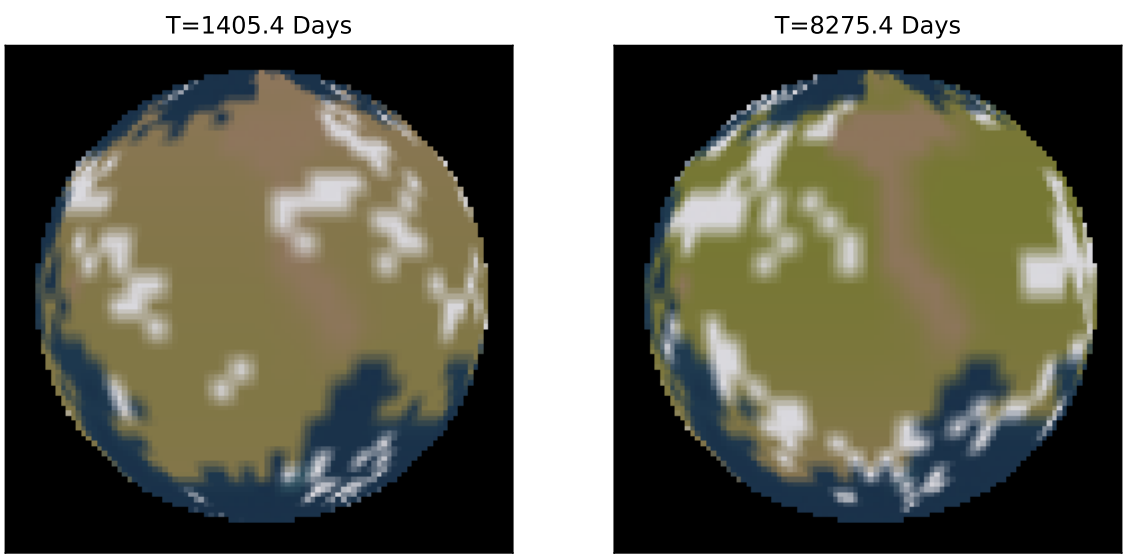

Figure 4: Maps of the surface of the candidate planet taken at two different times. Times are indicated above each image relative to the times shown in the radial velocity curve. Those maps are shown here. Tan areas indicate what we believe to be land, while blue-ish areas indicate what we believe to be liquid regions of some kind. Other colors present reflect the visible color as best as we are able to measure.