AST251 Project 3 – Evaluating Claims of Extraterrestrial Messaging
duongka2
Planet 3

Friday 6th June, 2070

We have identified what may be an indication of extraterrestrial intelligence, as well as the planet where it may have originated. This document summarizes the information gathered so far about the candidate message and its candidate planet of origin.

Potential evidence for extraterrestrial intelligence

Astronomers have detected a broadband optical transmission that appears to have originated from this planet's solar system. The transmission is believed to contain an image and is displayed below with the most likely aspect ratio. The transmission lasted a short duration and then stopped. The transmission is shown below:

```
000111111111111111111111111111111111111111111111111111111111111111111111111111111000
000110111111110100000000100000000000001101111111101000000001000000000000000001000
000110011111110010000000100000000000001100111111100100000001000000000000000001000
000110001111110001000000100000000000001100011111100010000001000000000000000001000
000110000111110000100000100000000000001100001111100001000001000000000000000001000
000110000011110000010000100000000000001100000111100000100001000000000000000001000
000110000001110000001000100000000000001100000011100000010001000000000000000001000
000110000000110000000100100000000000001100000001100000001001000000000000000001000
000110000000011000000010100000000000001100000000110000000101000000000000000001000
000111111111111111111111111111111111111111111111111111111111111111111111111111000
```

This signal was first noticed at UTC 2060-10-09/04:07.

Parameters of the candidate planet of origin and its host star

Spectral Type	G
Stellar Luminosity (Solar Units)	0.579
Stellar Mass (Solar Masses)	0.872
Distance to Star (lightyears)	18.1
Planet Mass (Earth masses)	0.6
Atmospheric Pressure (atm)	6.8

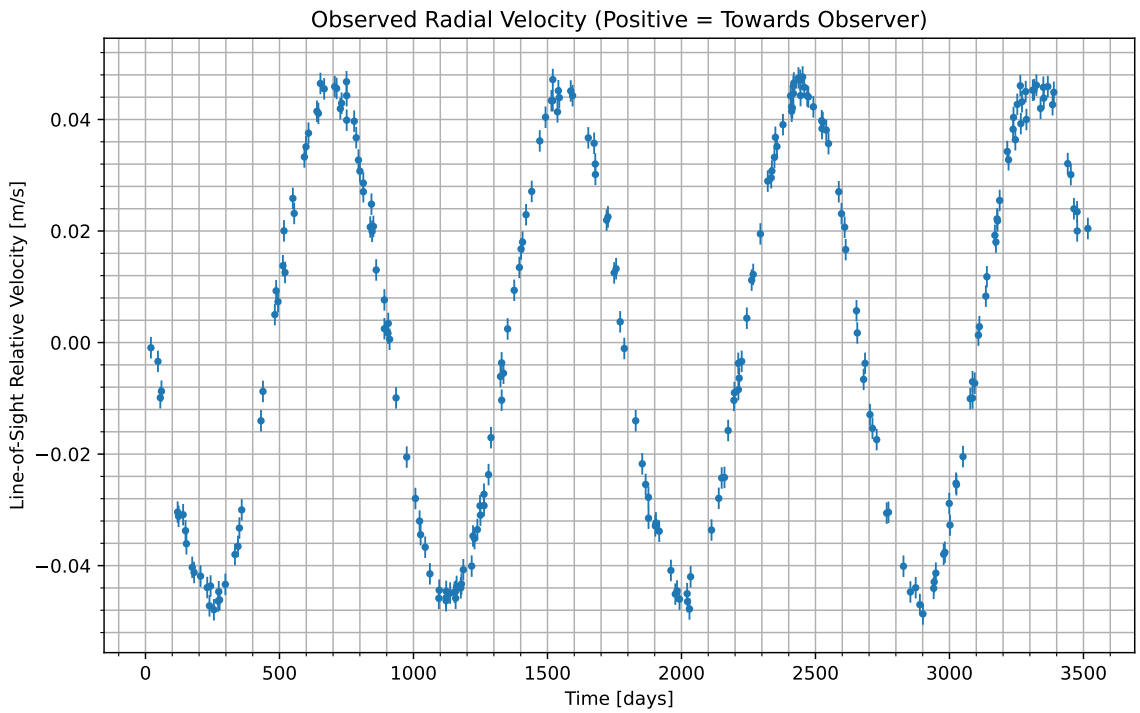

Figure 1: We have isolated the radial velocity of the host star due to the candidate planet. Data begins at UTC 2060-10-12/04:01. Positive values indicate the velocity at which the star is moving towards us; negative indicate the velocity at which it is moving away.

Atmospheric composition of the candidate planet (percent by volume)

Molecule	Concentration
H_2S	49.9
N_2	26.3
CO_2	3.74
SO	7.98
SO_2	2.41
HF	0.117
CO	8.17
S_2O	1.38E-06
S_2O_2	0.00367

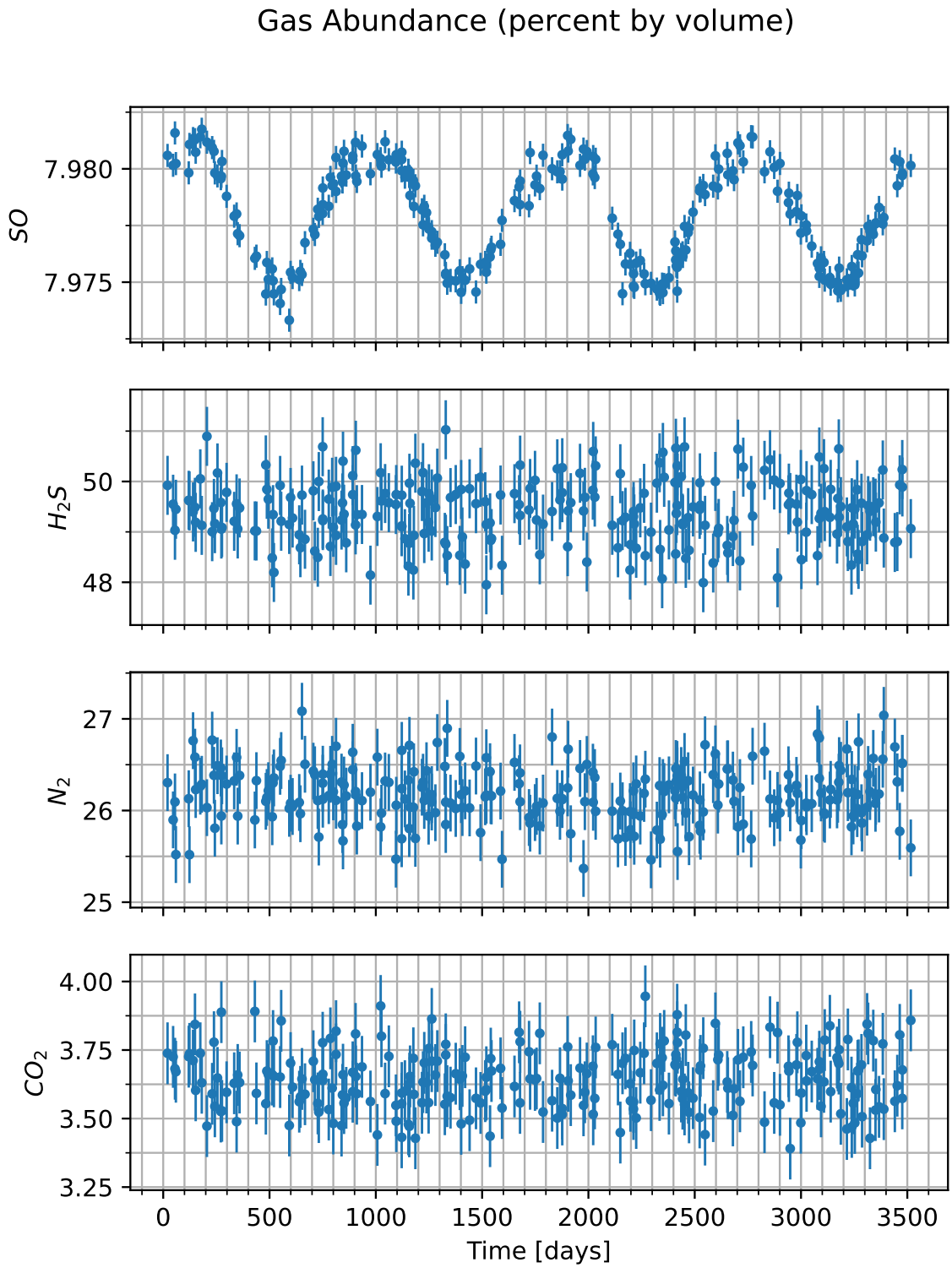

Figure 2: Concentration of various gases in the atmosphere of the candidate planet versus time. Note that the y-axis will usually only show the variation multiplied by some factor, shown in the upper left, and then added to some normal amount, also in the upper-left.

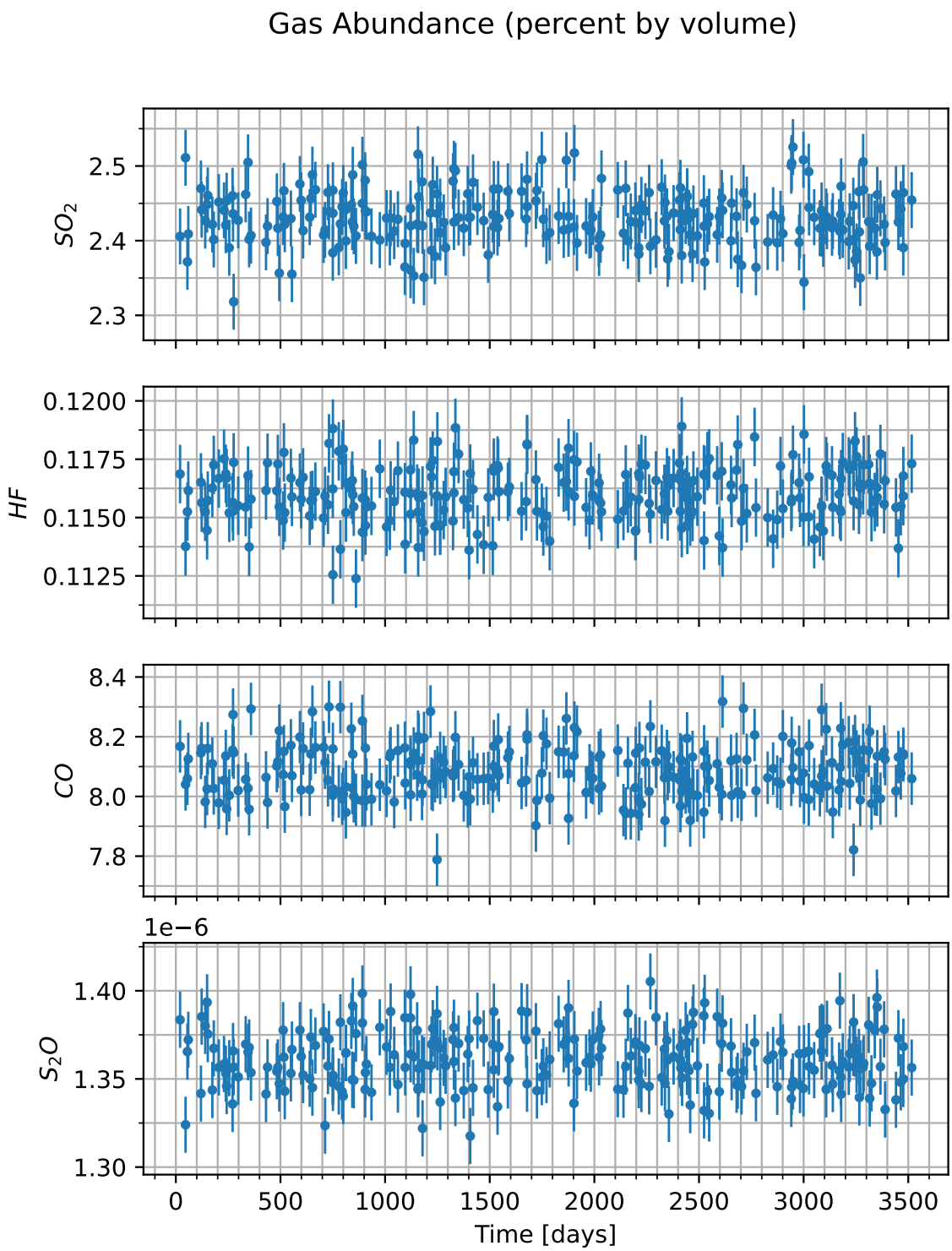

Figure 3: Concentration of various additional gases in the atmosphere of the candidate planet versus time. Note that the y-axis will usually only show the variation multiplied by some factor, shown in the upper left, and then added to some normal amount, also in the upper-left.

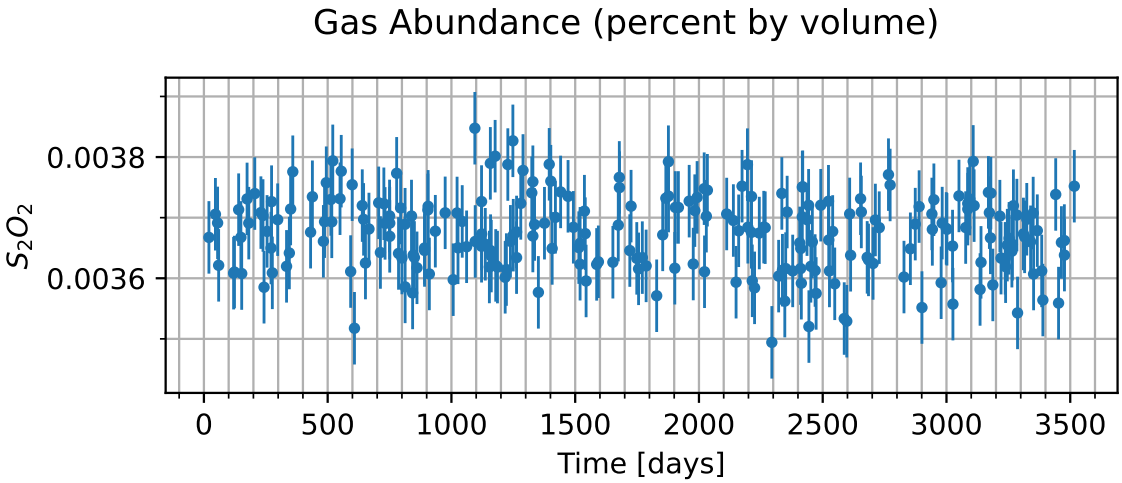

Figure 4: Concentration of various additional gases in the atmosphere of the candidate planet versus time. Note that the y-axis will usually only show the variation multiplied by some factor, shown in the upper left, and then added to some normal amount, also in the upper-left.

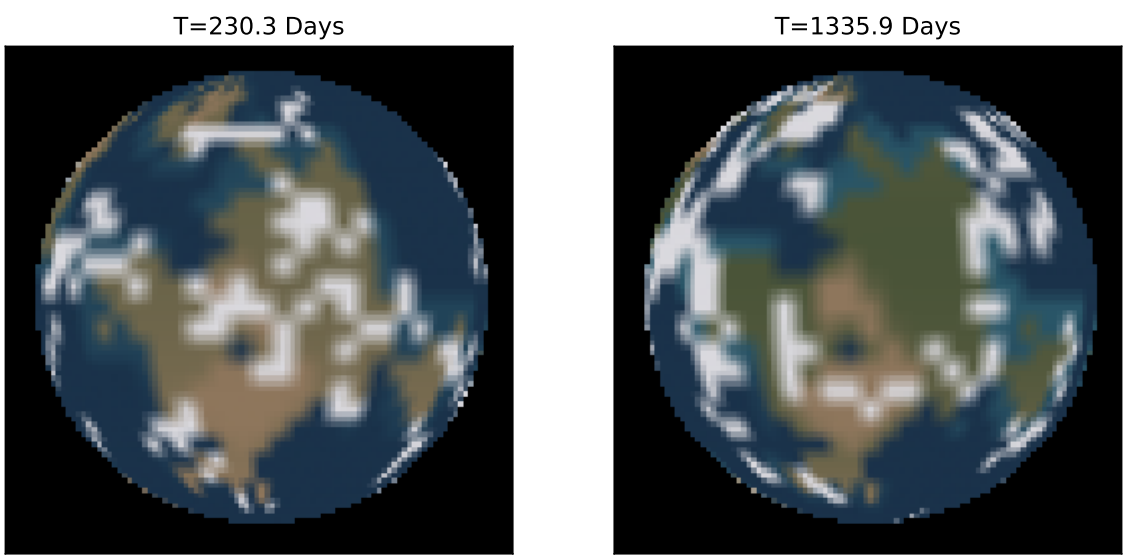

Figure 5: Maps of the surface of the candidate planet taken at two different times. Times are indicated above each image relative to the times shown in the radial velocity curve. Those maps are shown here. Tan areas indicate what we believe to be land, while blue-ish areas indicate what we believe to be liquid regions of some kind. Other colors present reflect the visible color as best as we are able to measure.