AST251 Project 3 – Evaluating Claims of Extraterrestrial Messaging
bornst14
Planet 1

Wednesday 14th July, 2100

We have identified what may be an indication of extraterrestrial intelligence, as well as the planet where it may have originated. This document summarizes the information gathered so far about the candidate message and its candidate planet of origin.

Potential evidence for extraterrestrial intelligence

Astronomers have detected a broadband microwave transmission that appears to have originated from this planet's solar system. The transmission is believed to contain an image and is displayed below with the most likely aspect ratio. The transmission lasted a short duration and then stopped. The transmission is shown below:

```
1010000000000000000000000000000000000000000000000000000000000000000000000000000101
1010000000001000000000101111111000001110000011111110010111111100000111000001 01
1010000000011100000000110111111000110001100001111111001101111110001111111001 01
1010000000111110000000111011111100010000010000011111001110111111000111111001 01
1010000001111111000001111011111001000000010000011111001111011111001111111110101
1010000011111111100001111101111001000000010000001111001111101111001111111110101
1010000111111111110001111110111001000000010000000111001111110111001111111110101
1010001111111111111000111111101100010000010000000001100111111101100011111100101
1010011111111111111100111111110100011000110000000000100111111110100011111100101
1010000000000000000000000000000000000011100000000000000000000000000000001110000101
```

This signal was first noticed at UTC 2100-03-31/21:10.

Parameters of the candidate planet of origin and its host star

Spectral Type	M
Stellar Luminosity (Solar Units)	0.00267
Stellar Mass (Solar Masses)	0.194
Distance to Star (lightyears)	13.9
Planet Mass (Earth masses)	2.1
Atmospheric Pressure (atm)	6.1

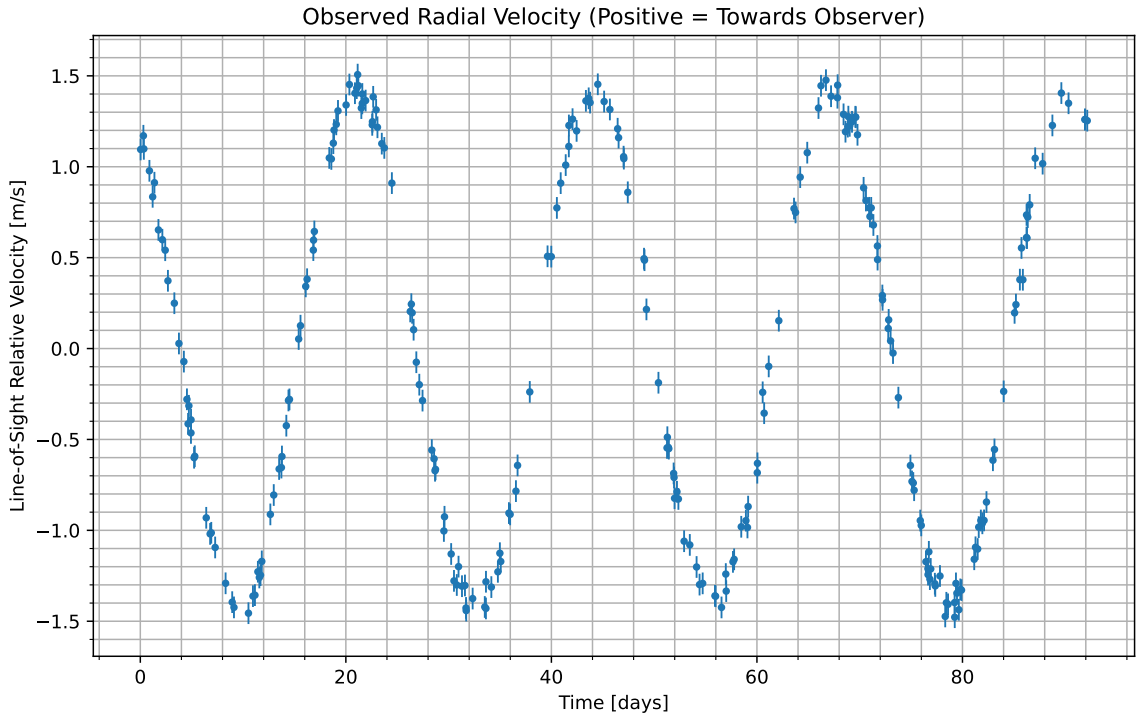

Figure 1: We have isolated the radial velocity of the host star due to the candidate planet. Data begins at UTC 2100-04-03/20:53. Positive values indicate the velocity at which the star is moving towards us; negative indicate the velocity at which it is moving away.

Atmospheric composition of the candidate planet (percent by volume)

Molecule	Concentration
N_2	15.7
CO_2	10.1
H_2	37.6
O_2	21
H_2O	15.6

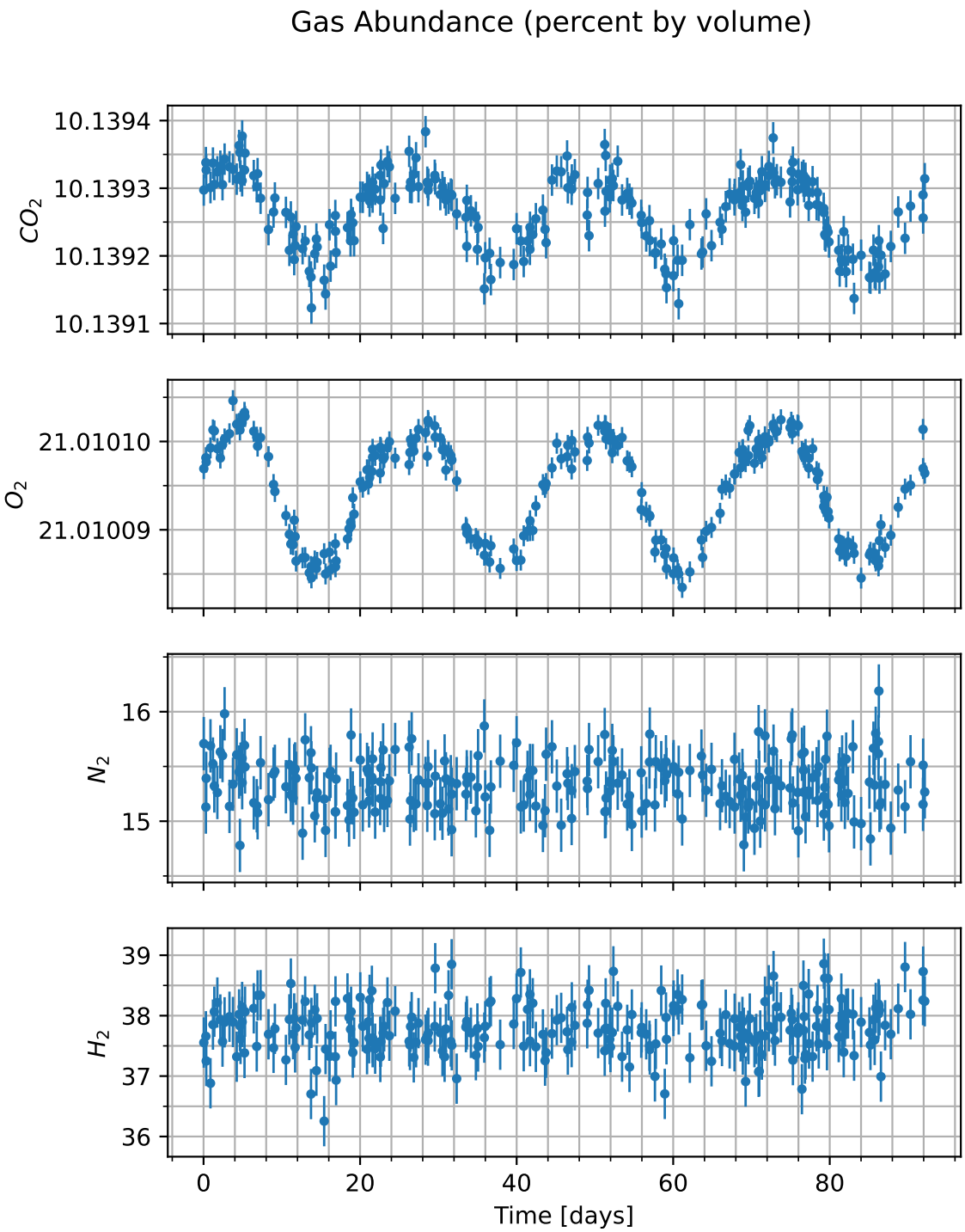

Figure 2: Concentration of various gases in the atmosphere of the candidate planet versus time. Note that the y-axis will usually only show the variation multiplied by some factor, shown in the upper left, and then added to some normal amount, also in the upper-left.

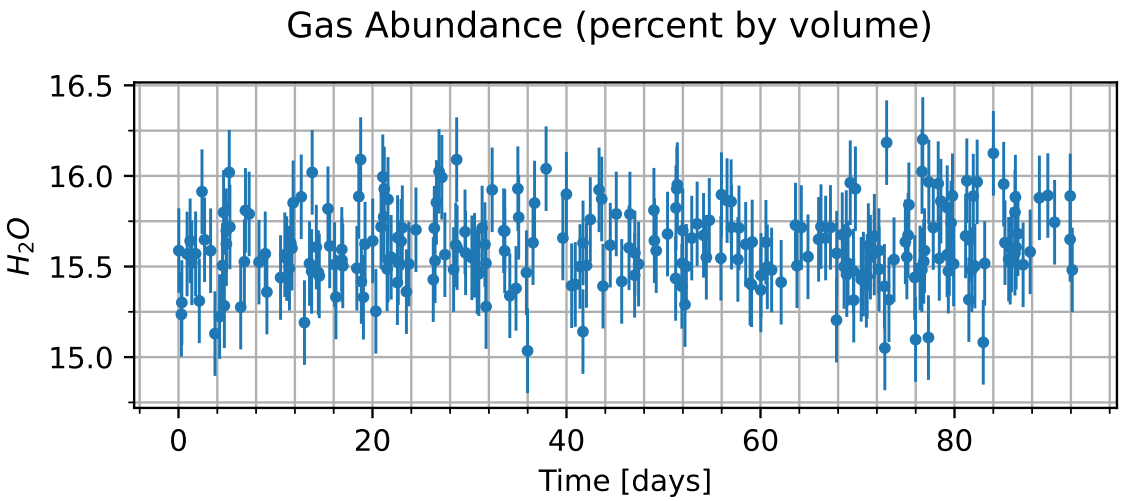

Figure 3: Concentration of various additional gases in the atmosphere of the candidate planet versus time. Note that the y-axis will usually only show the variation multiplied by some factor, shown in the upper left, and then added to some normal amount, also in the upper-left.

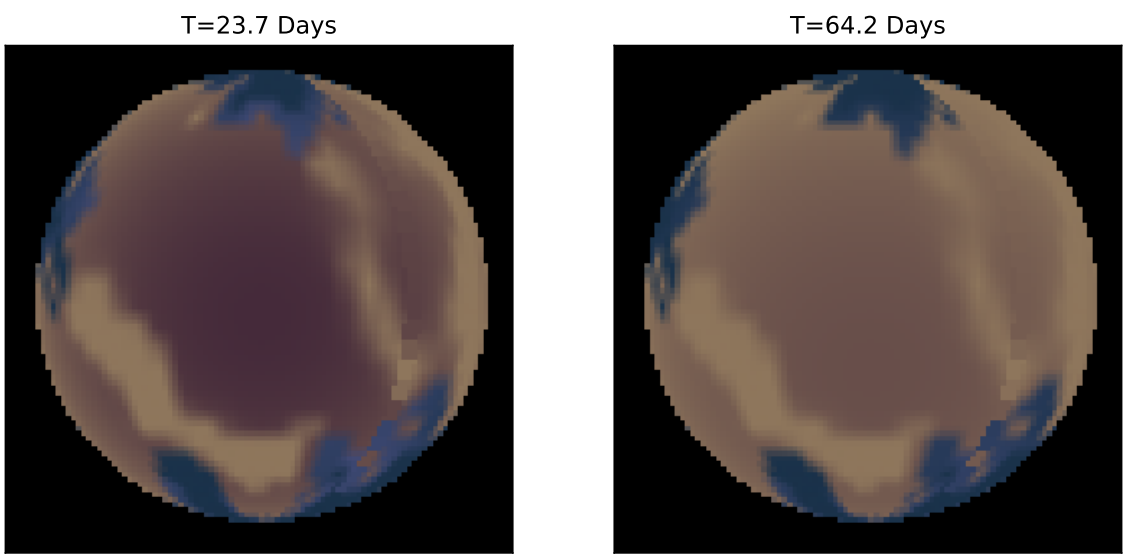

Figure 4: Maps of the surface of the candidate planet taken at two different times. Times are indicated above each image relative to the times shown in the radial velocity curve. Those maps are shown here. Tan areas indicate what we believe to be land, while blue-ish areas indicate what we believe to be liquid regions of some kind. Other colors present reflect the visible color as best as we are able to measure.