AST251 Project 3 – Evaluating Claims of Extraterrestrial Messaging
ahmedir2
Planet 1

Wednesday 15th August, 2091

We have identified what may be an indication of extraterrestrial intelligence, as well as the planet where it may have originated. This document summarizes the information gathered so far about the candidate message and its candidate planet of origin.

Potential evidence for extraterrestrial intelligence

Astronomers have detected a narrowband optical transmission that appears to have originated from this planet's solar system. The transmission is believed to contain an image and is displayed below with the most likely aspect ratio. The transmission lasted a short duration and then stopped. The transmission is shown below:

```
0101111111111111111111111111111111111100100010000100000101 0
0101111100011111011111111101000000001001000100001000001010
0101110000000111001111111100100000001111000100001000001010
0101110000000111000111111100010000001111111100001000001010
0101100000000011000011111100001000001111111111111000001010
0101100000000011000001111100000100001111111111111111111010
0101100000000011000000111100000010001111111111111111111010
0101110000000111000000011100000000100111111111111111111010
0101110000000111000000001100000000101111111111111111111010
0101111100011111111111111111111111111111111111111111111010
```

This signal was first noticed at UTC 2089-01-29/16:12.

Parameters of the candidate planet of origin and its host star

Spectral Type	K
Stellar Luminosity (Solar Units)	0.0889
Stellar Mass (Solar Masses)	0.546
Distance to Star (lightyears)	33.9
Planet Mass (Earth masses)	0.7
Atmospheric Pressure (atm)	0.5

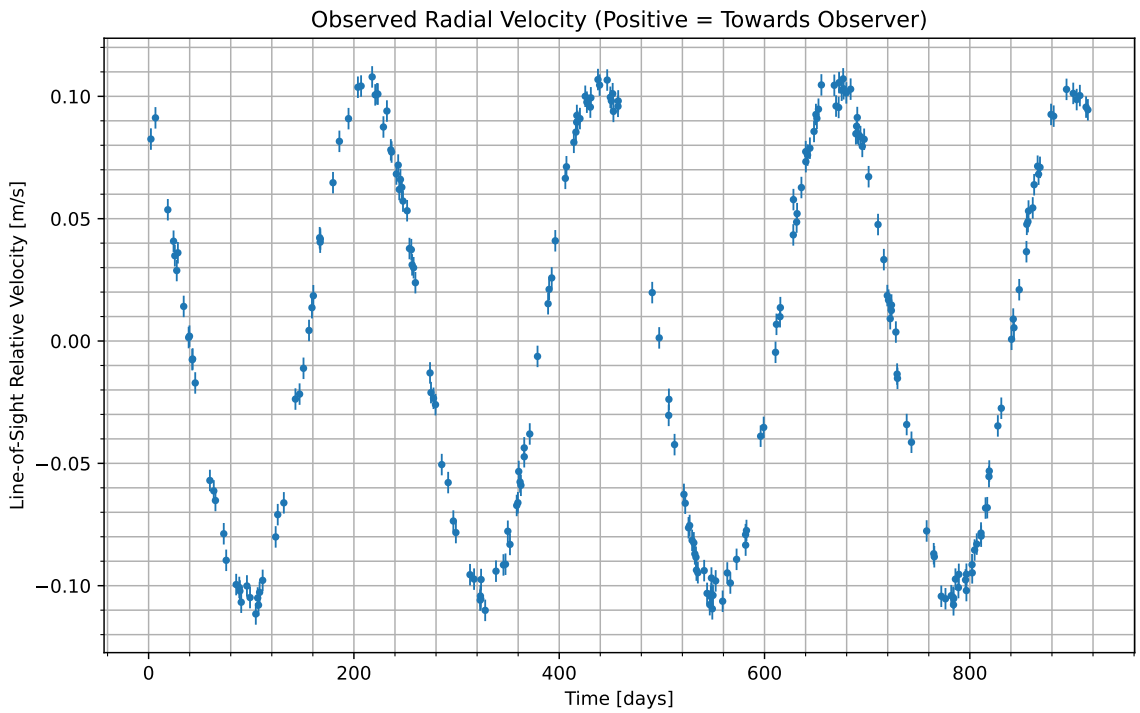

Figure 1: We have isolated the radial velocity of the host star due to the candidate planet. Data begins at UTC 2089-01-29/19:30. Positive values indicate the velocity at which the star is moving towards us; negative indicate the velocity at which it is moving away.

Atmospheric composition of the candidate planet (percent by volume)

Molecule	Concentration
CO_2	21.9
N_2	13.8
CO	6.4
CH_4	44.3
NH_3	4.87
HCN	8.82

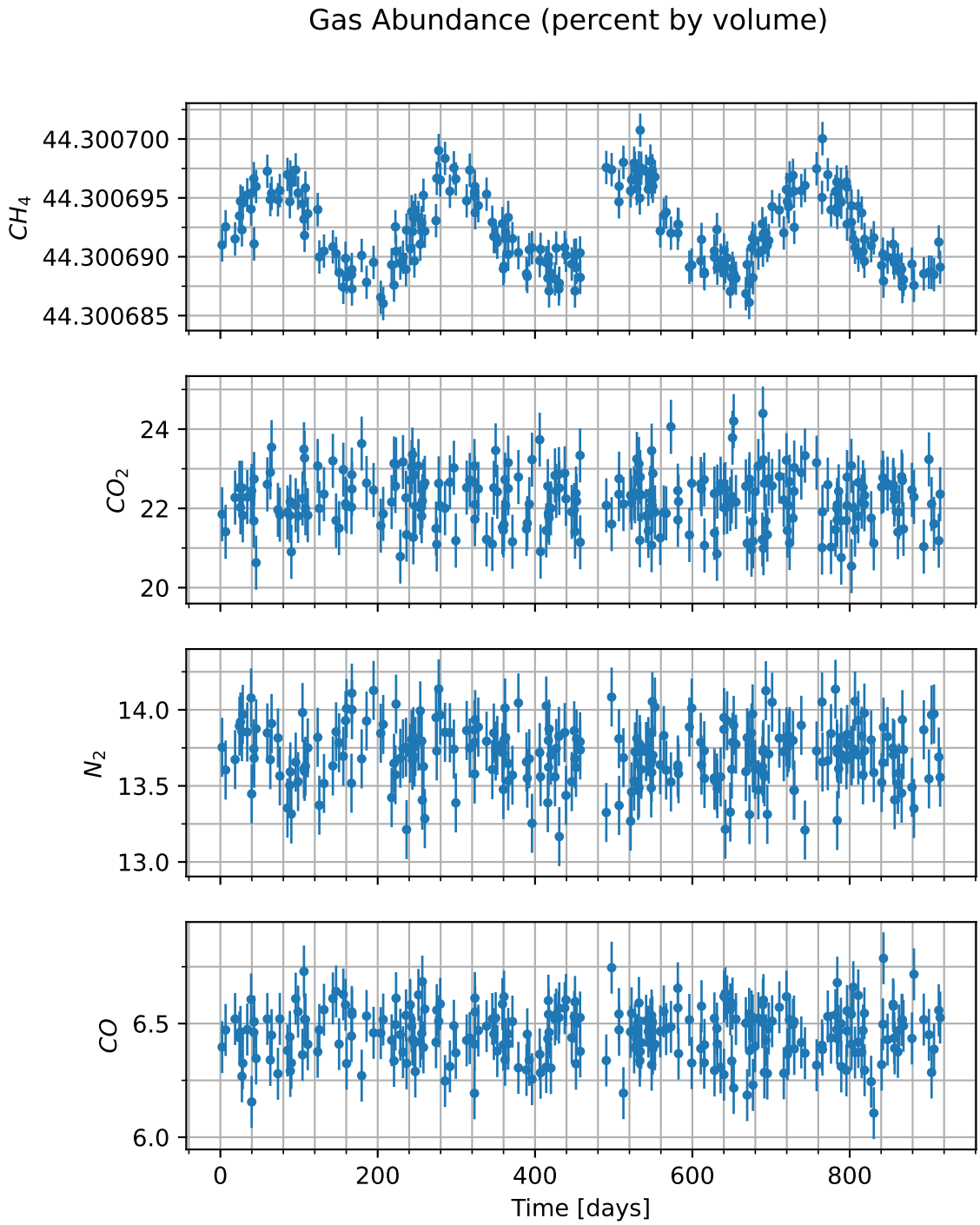

Figure 2: Concentration of various gases in the atmosphere of the candidate planet versus time. Note that the y-axis will usually only show the variation multiplied by some factor, shown in the upper left, and then added to some normal amount, also in the upper-left.

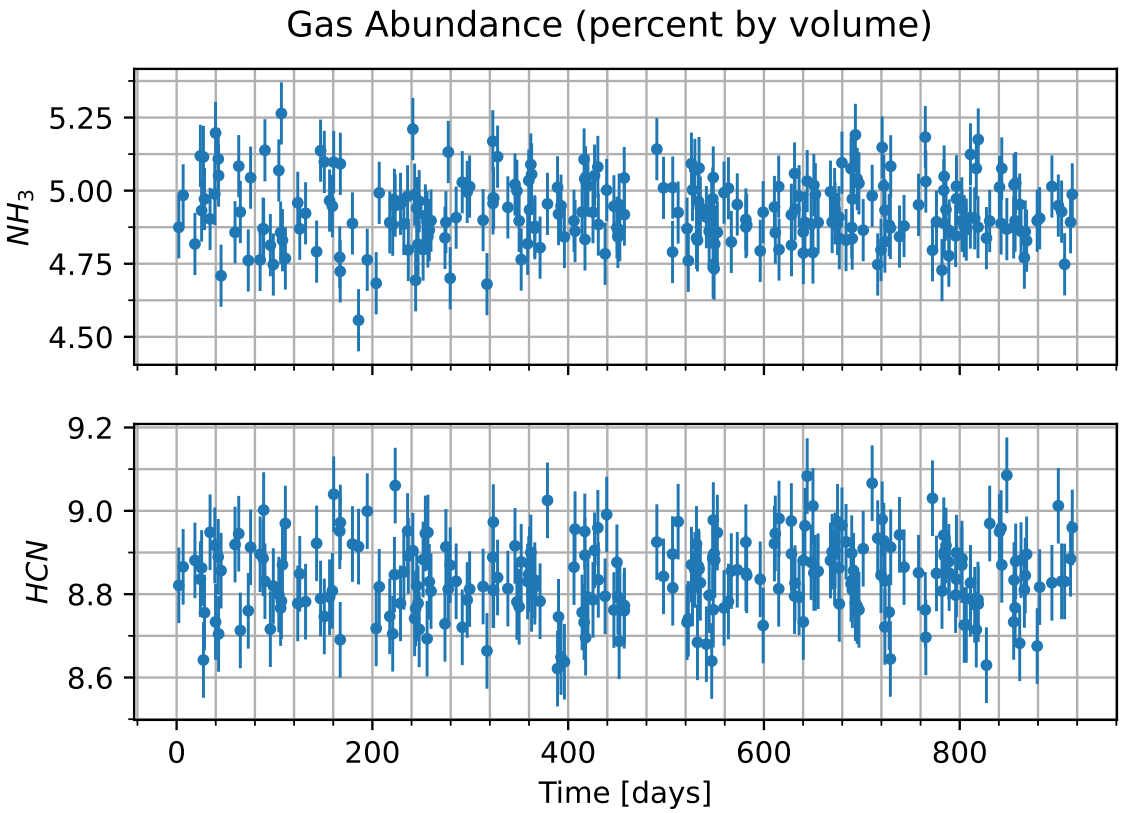

Figure 3: Concentration of various additional gases in the atmosphere of the candidate planet versus time. Note that the y-axis will usually only show the variation multiplied by some factor, shown in the upper left, and then added to some normal amount, also in the upper-left.

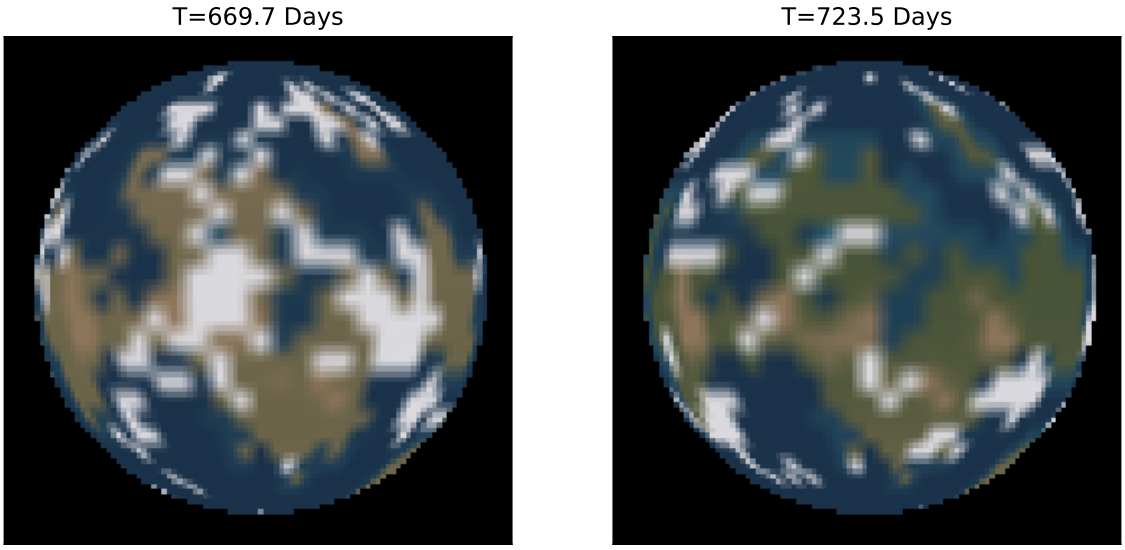

Figure 4: Maps of the surface of the candidate planet taken at two different times. Times are indicated above each image relative to the times shown in the radial velocity curve. Those maps are shown here. Tan areas indicate what we believe to be land, while blue-ish areas indicate what we believe to be liquid regions of some kind. Other colors present reflect the visible color as best as we are able to measure.